Addisjon med terninger

© www.undervisningsmetoder.com

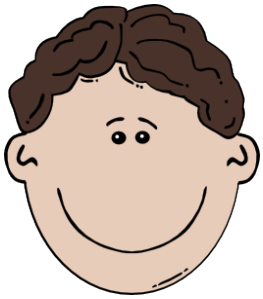

Navn: _____

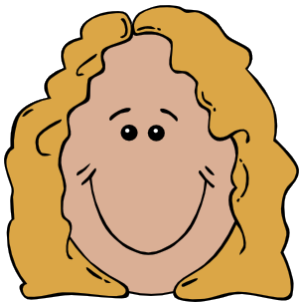

Tegn	Skriv regnestykket
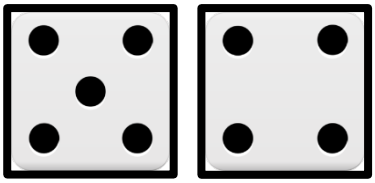	5 + 4 =

Tegn	Skriv regnestykket

© www.undervisningsmetoder.com