Å telle nedover

Navn: _____

Hvordan tenker du for å finne svaret?

© www.undervisningsmetoder.com

2 – 1 = _____

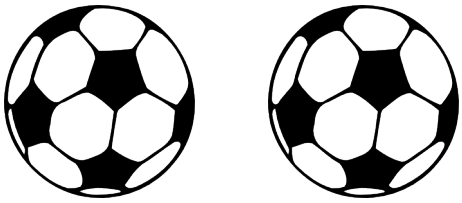

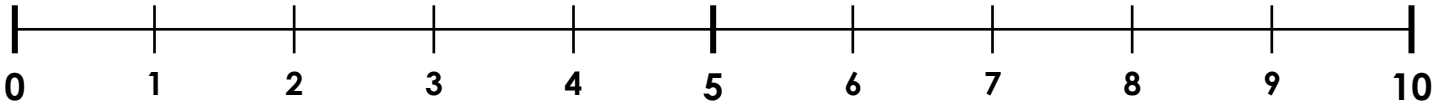

3 – 3 = _____

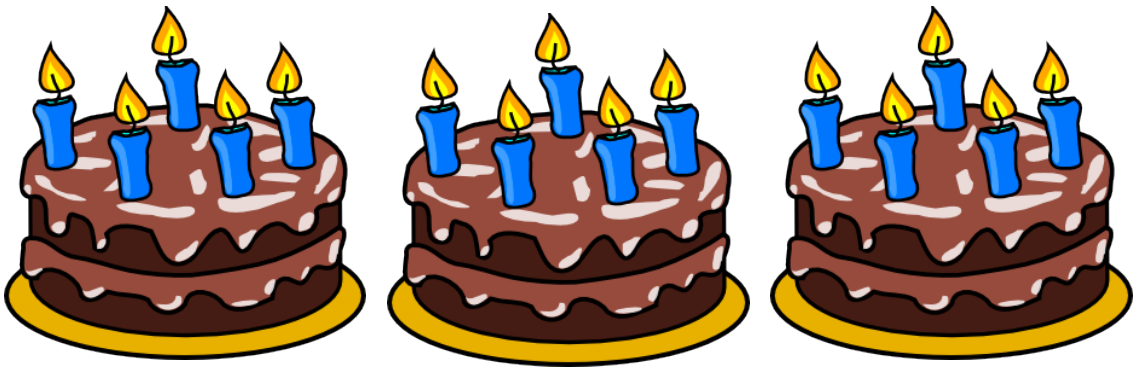

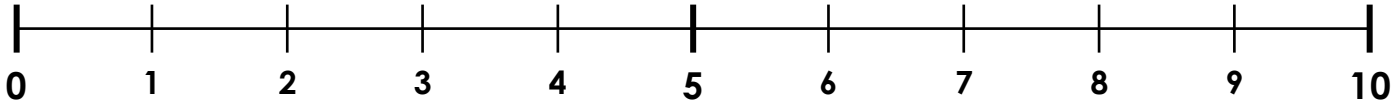

© www.undervisningsmetoder.com

7 – 2 = _____

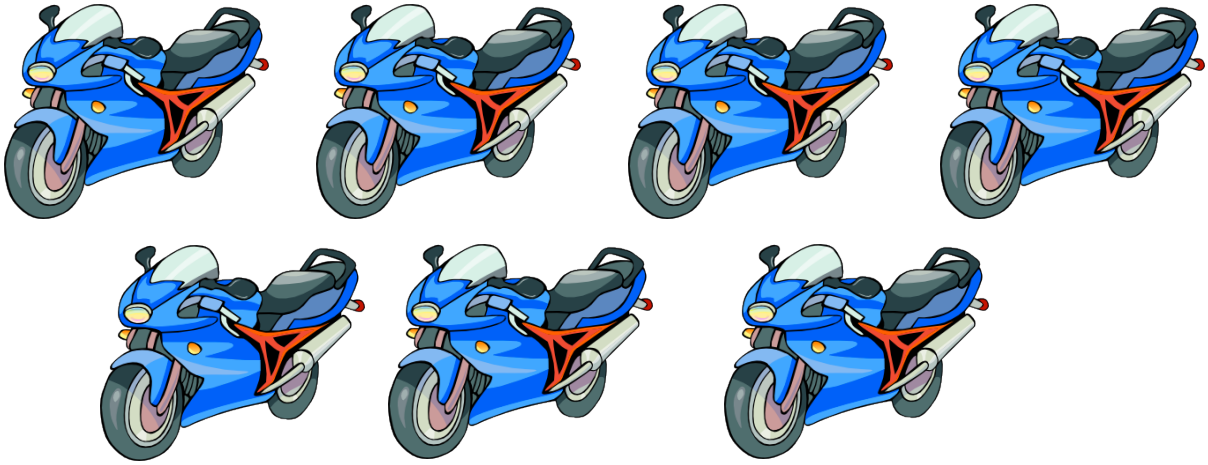

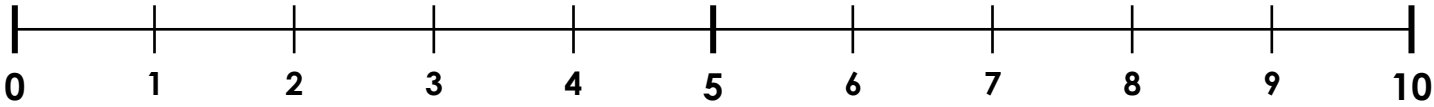

8 – 4 = _____

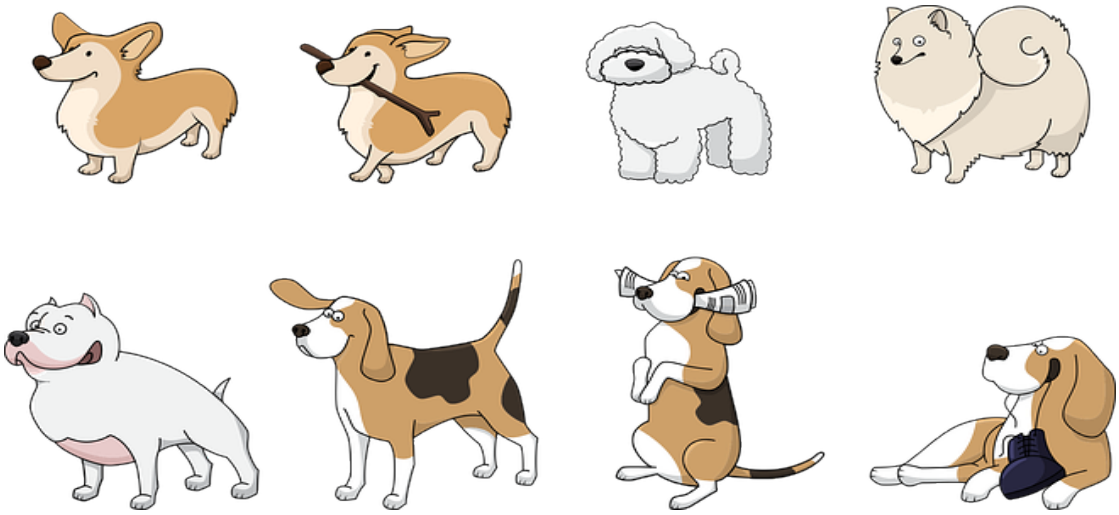

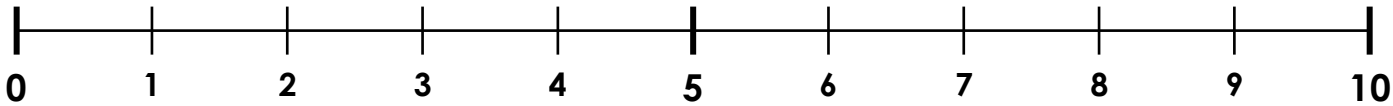

© www.undervisningsmetoder.com

10 – 5 = _____

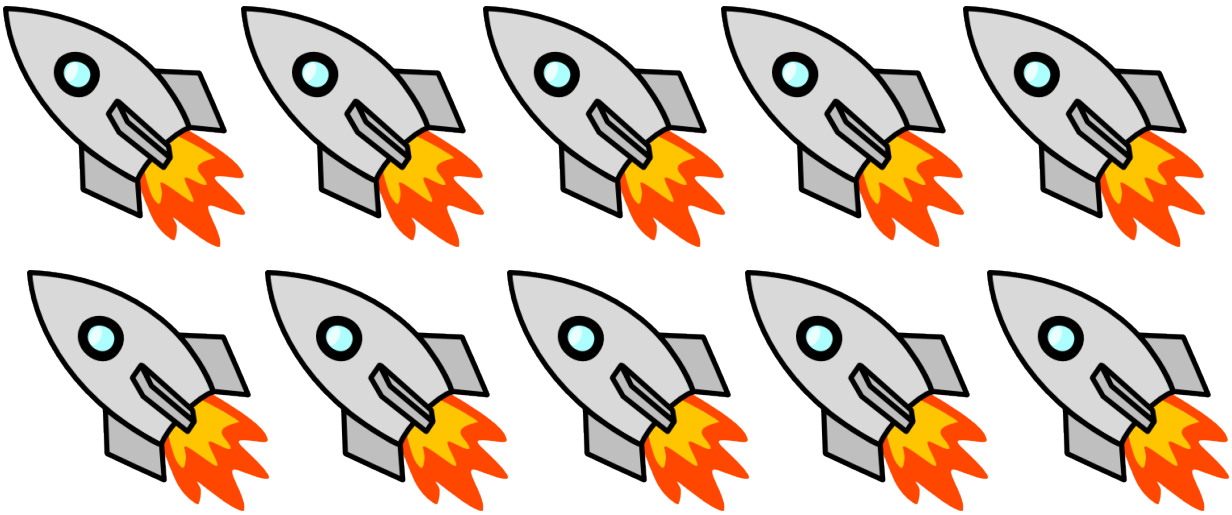

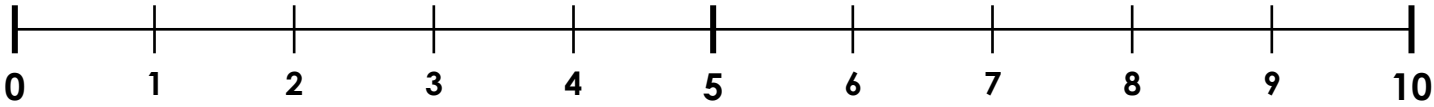

4 – 3 = _____

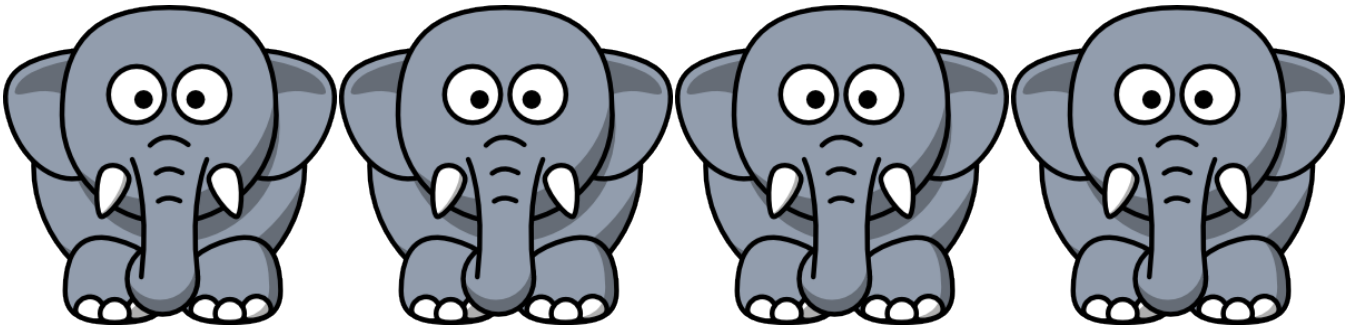

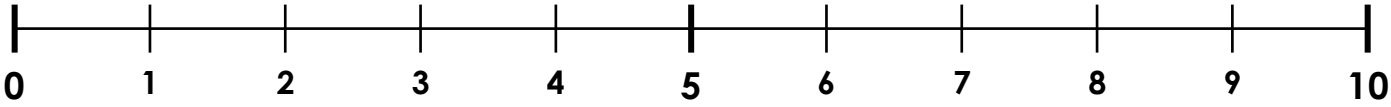

© www.undervisningsmetoder.com

9 – 2 = _____

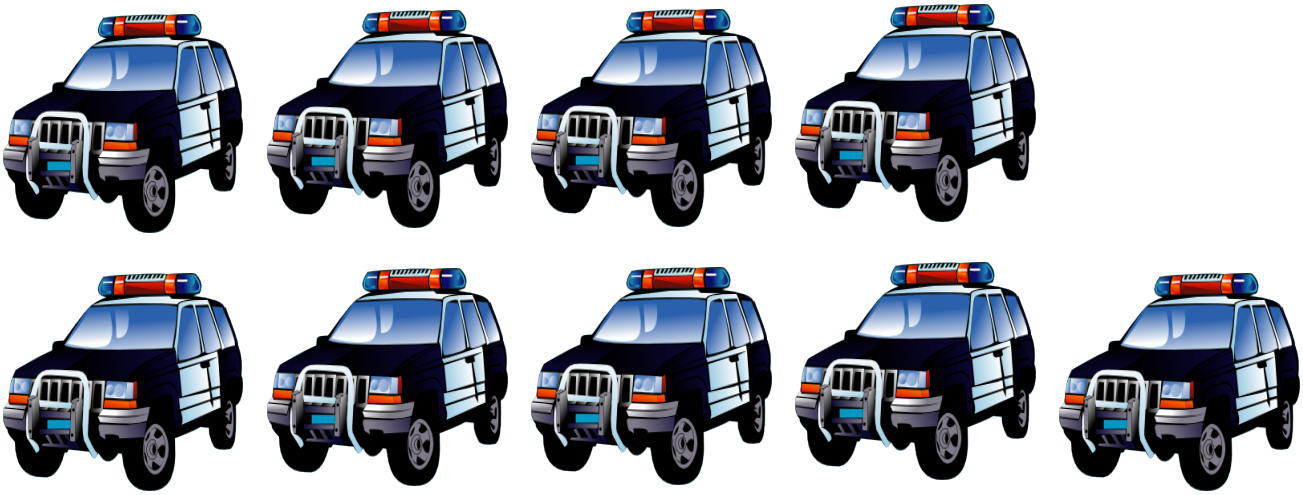

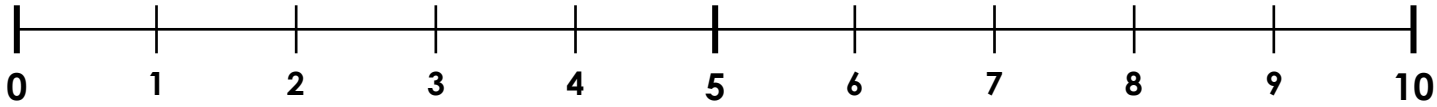

6 – 3 = _____

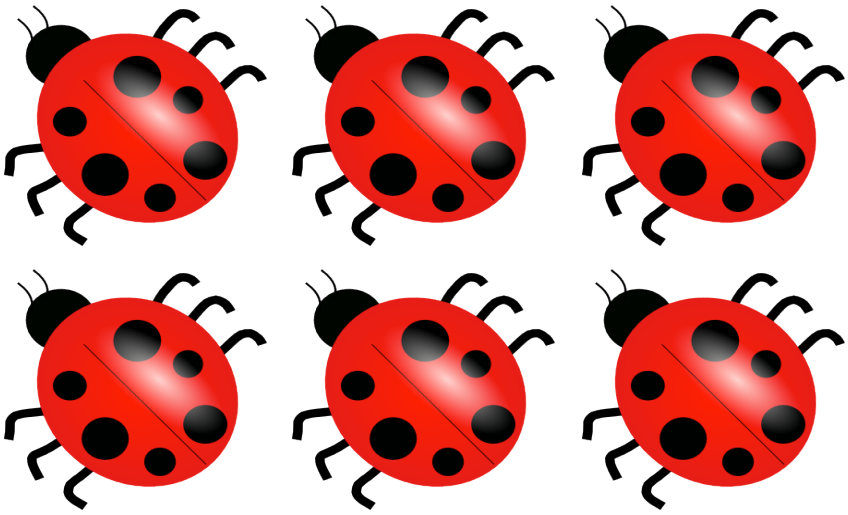

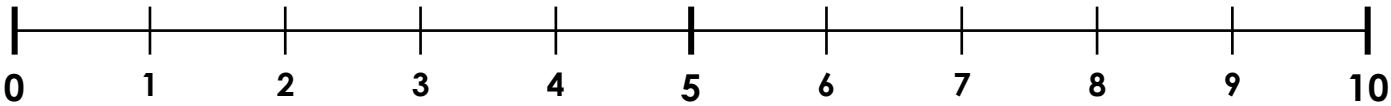