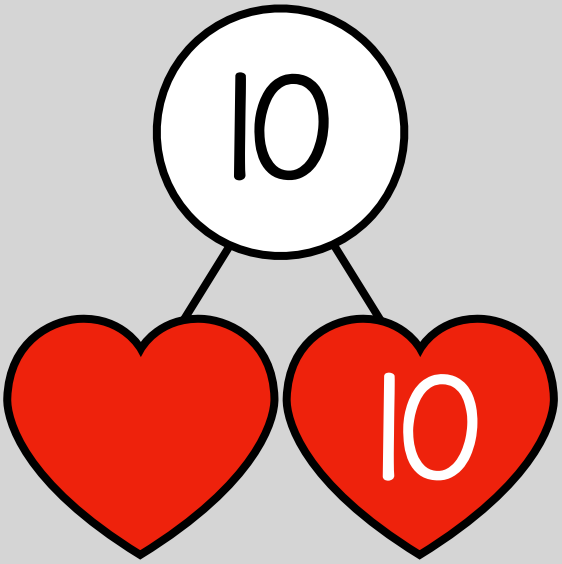

Hvilket tall mangler?

©undervisningsmetoder

1
10
4
0

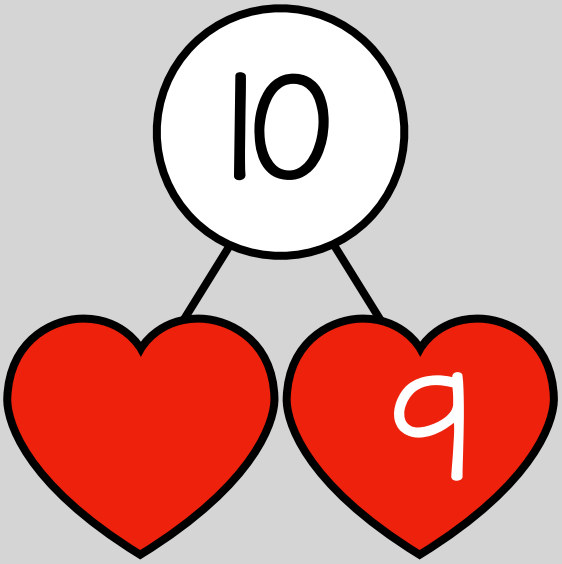

Hvilket tall mangler?

©undervisningsmetoder

8
3
1
5

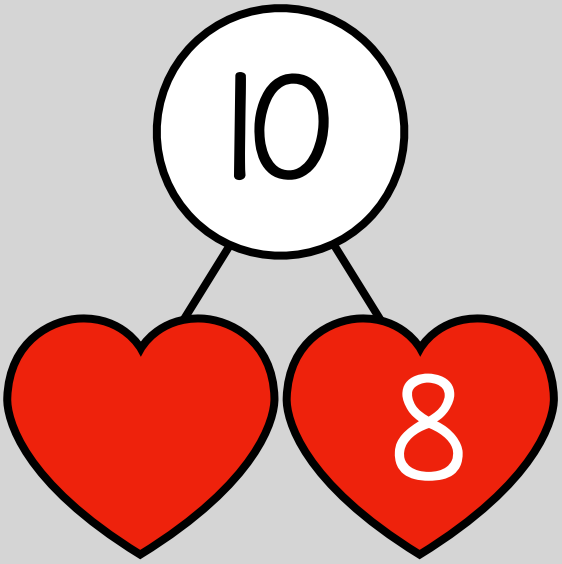

Hvilket tall mangler?

©undervisningsmetoder

1
2
3
4

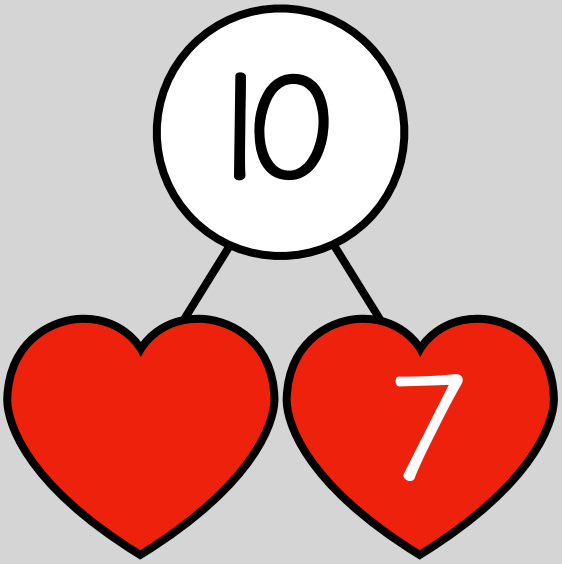

Hvilket tall mangler?

©undervisningsmetoder

4
3
2
1

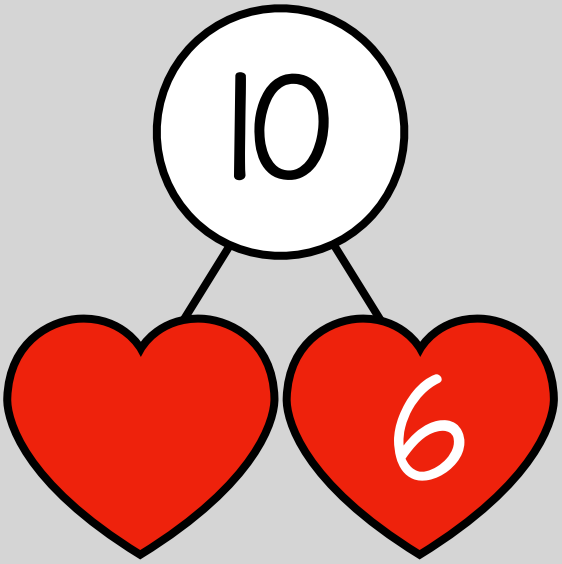

Hvilket tall mangler?

©undervisningsmetoder

6
3
4
5

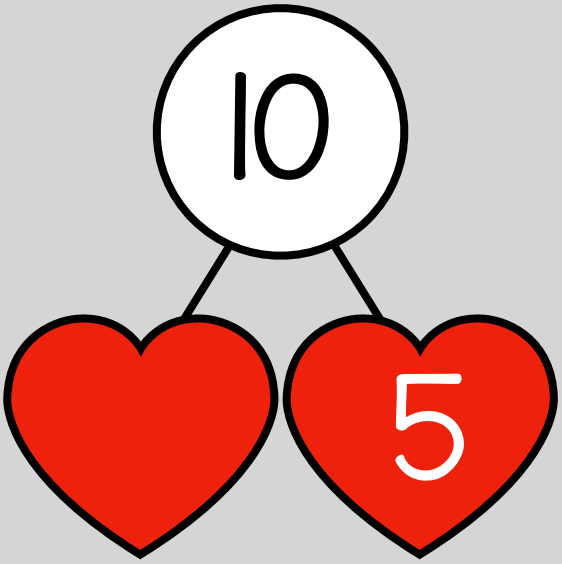

Hvilket tall mangler?

©undervisningsmetoder

6
4
7
5

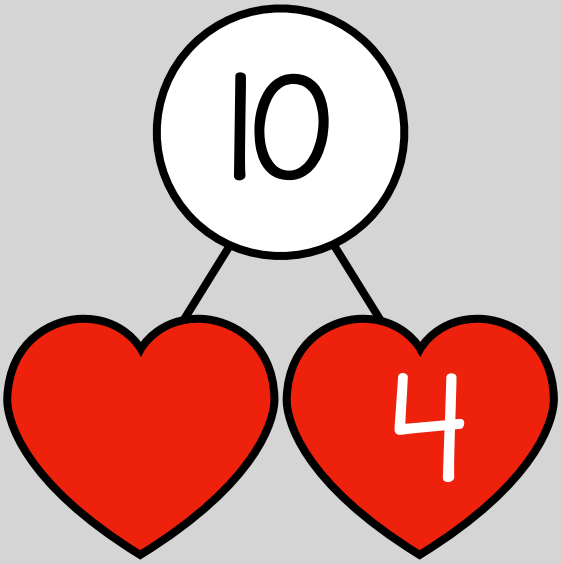

Hvilket tall mangler?

©undervisningsmetoder

4
5
6
7

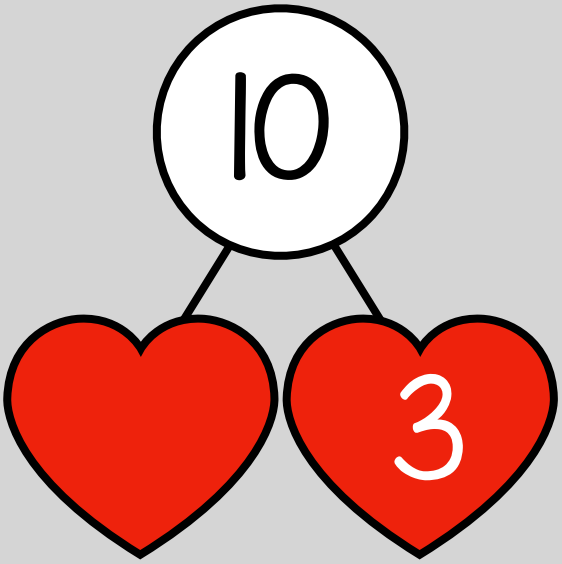

Hvilket tall mangler?

©undervisningsmetoder

8
7
5
2

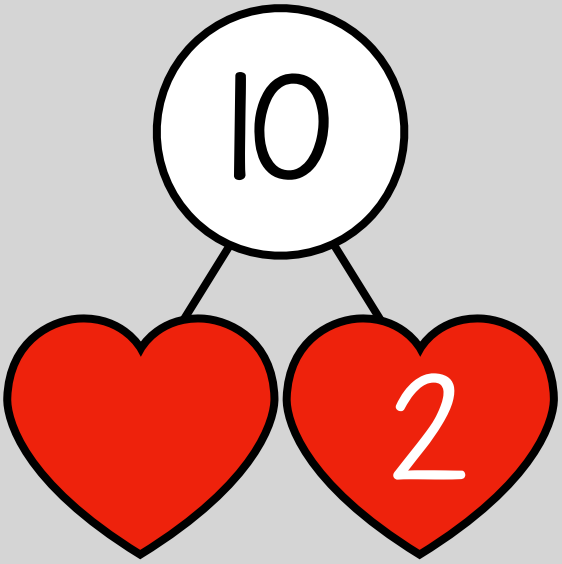

Hvilket tall mangler?

©undervisningsmetoder

8
7
9
0

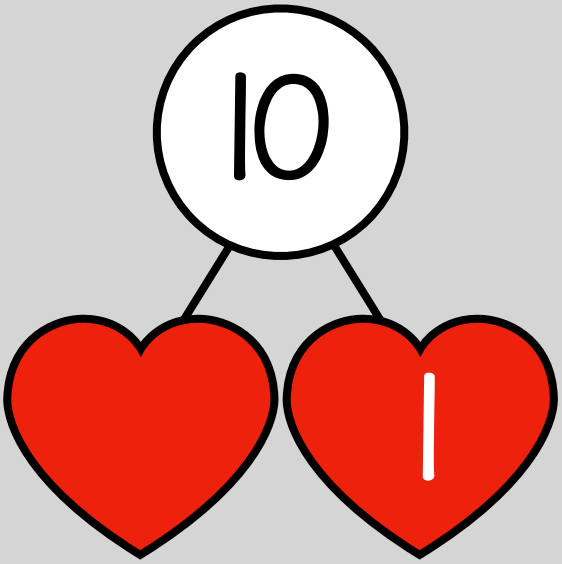

Hvilket tall mangler?

©undervisningsmetoder

7
5
3
9

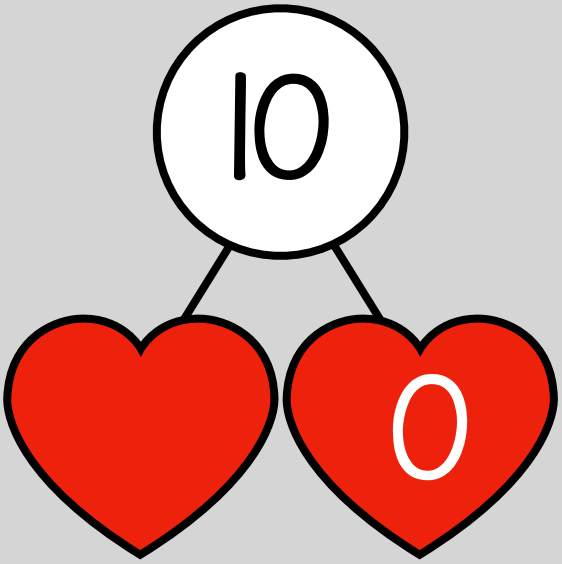

Hvilket tall mangler?

©undervisningsmetoder

5
10
1
3

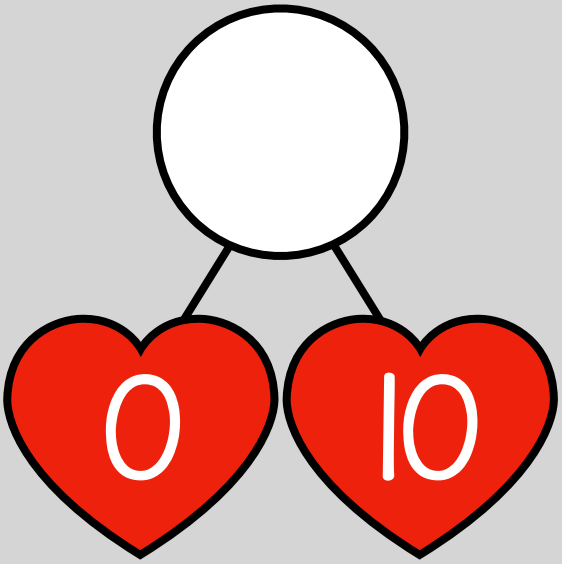

Hvilket tall mangler?

©undervisningsmetoder

10
1
9
4

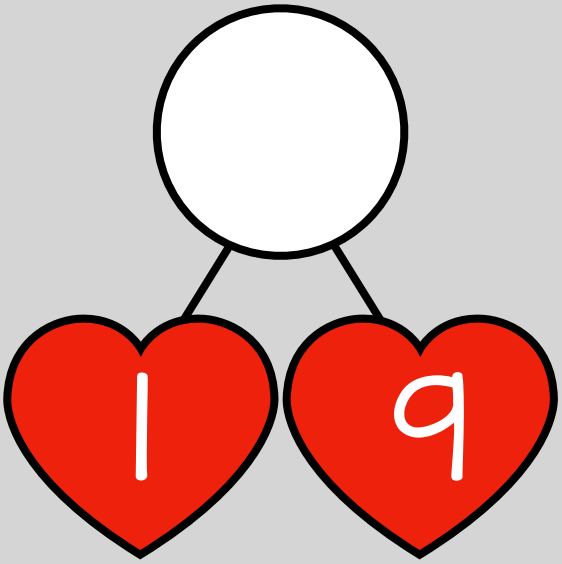

Hvilket tall mangler?

©undervisningsmetoder

8
10
5
6

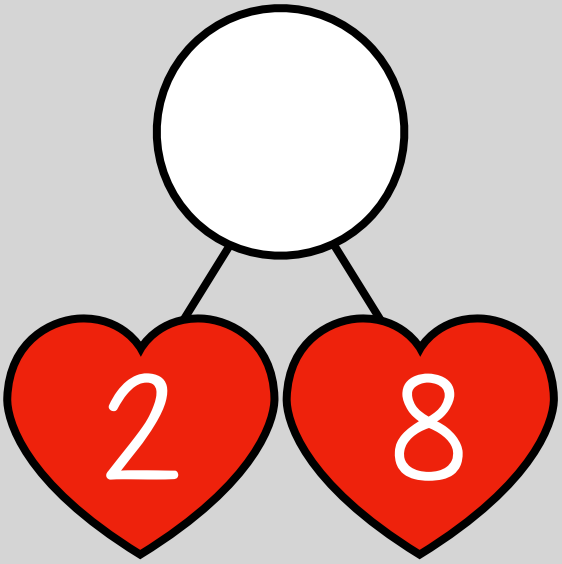

Hvilket tall mangler?

©undervisningsmetoder

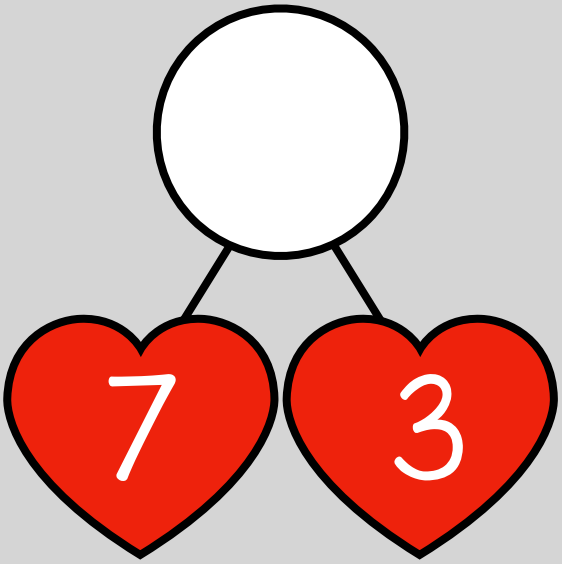

3
9
10
0

Hvilket tall mangler?

©undervisningsmetoder

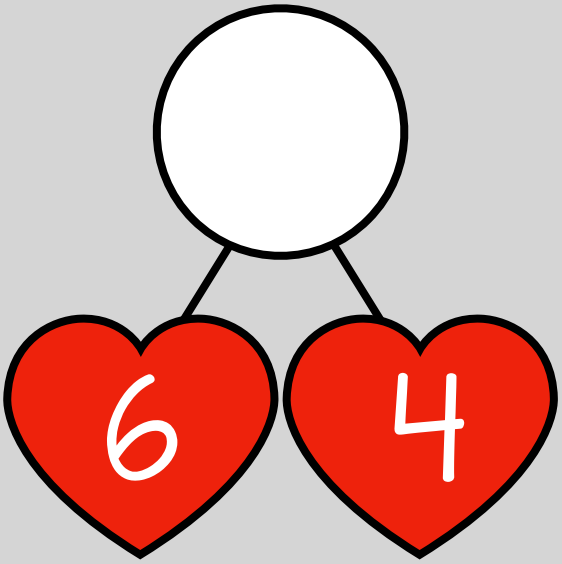

4
1
0
10

Hvilket tall mangler?

©undervisningsmetoder

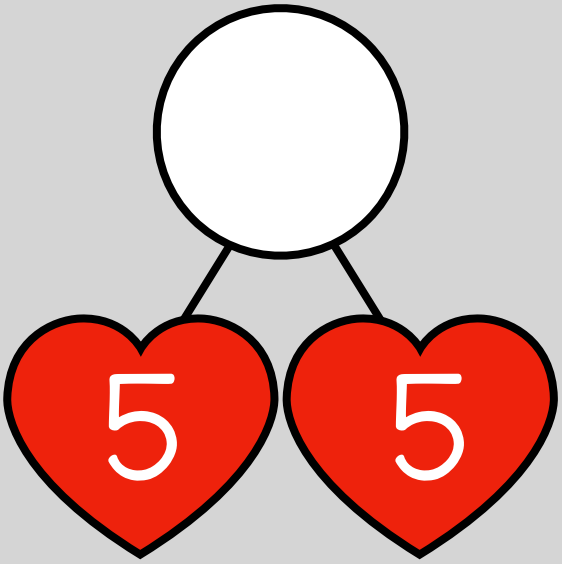

10
9
8
7

Hvilket tall mangler?

©undervisningsmetoder

5
10
4
9